Nome: **Data:** / /

Matemática para a vida **Prof.ª Eufrásia Bica**

Une as moedas de 1 cêntimo ao porta-moedas.

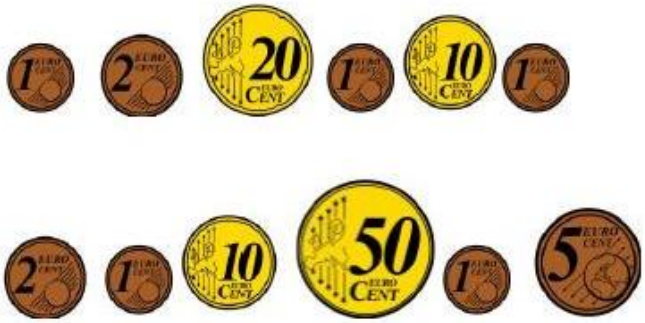

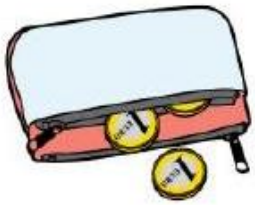

Rodeia as moedas de **CÊNTIMO**.

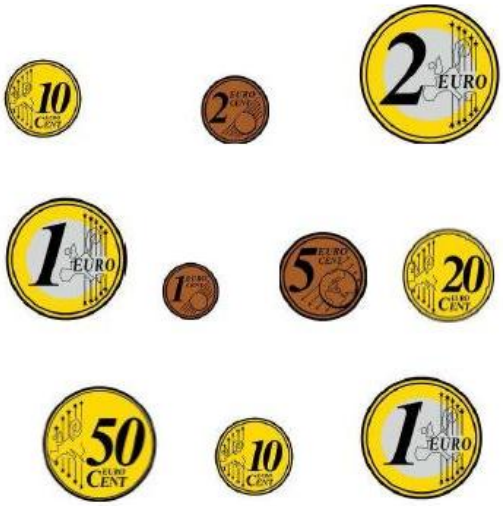

Rodeia as moedas de **2 EUROS**.

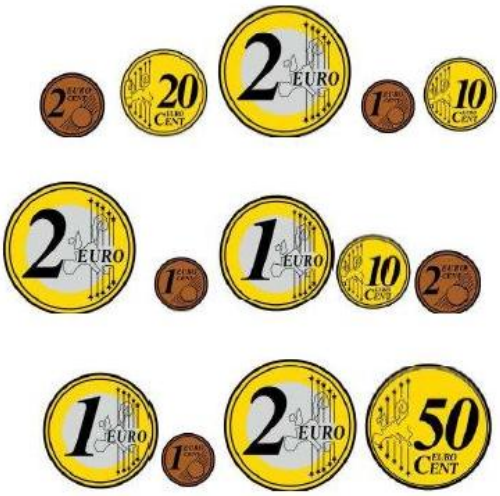

Resolve.

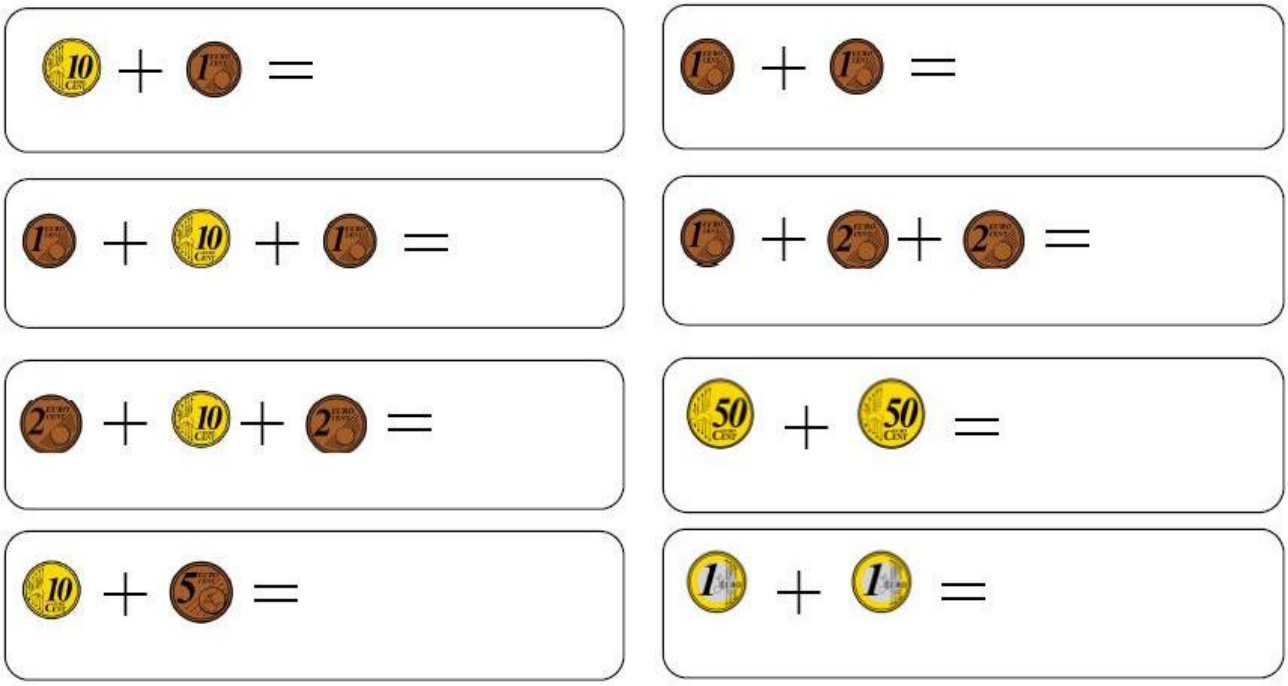

Rodeia as moedas para pagar…

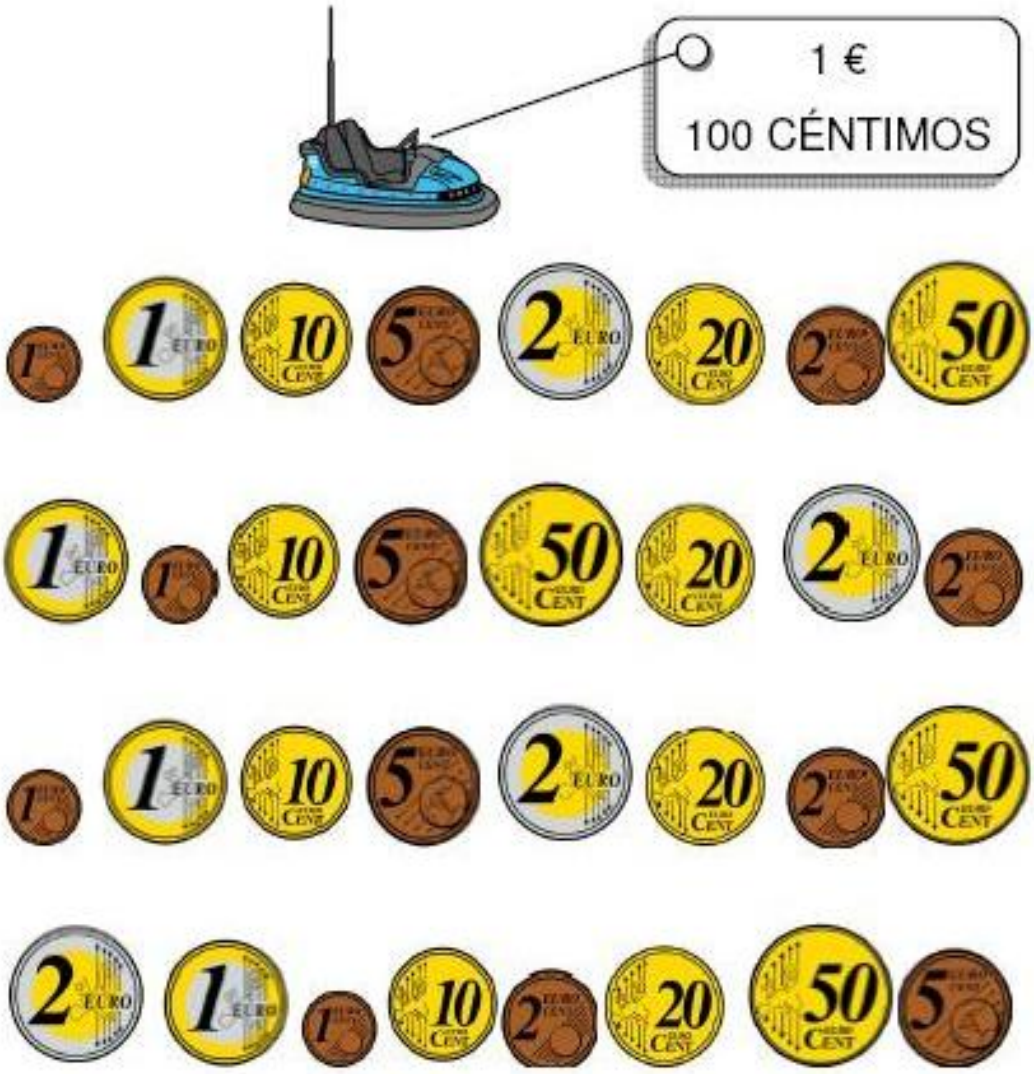

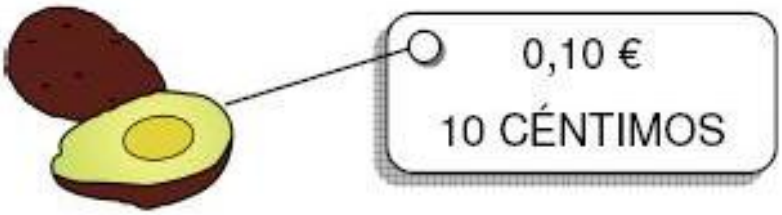
0,10 €
10 CÉNTIMOS

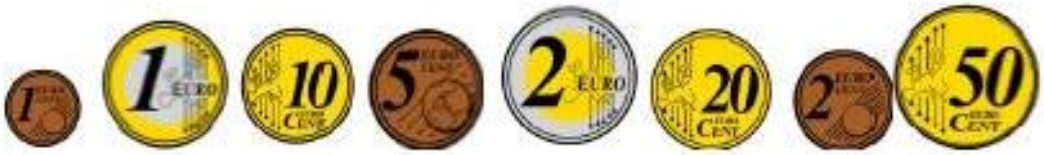

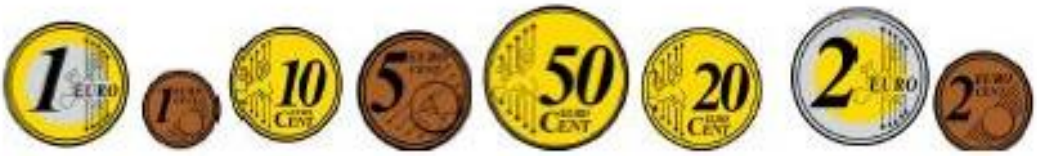

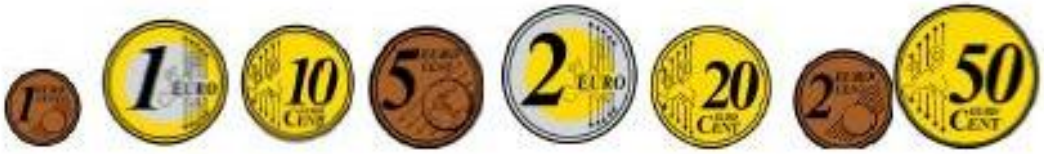

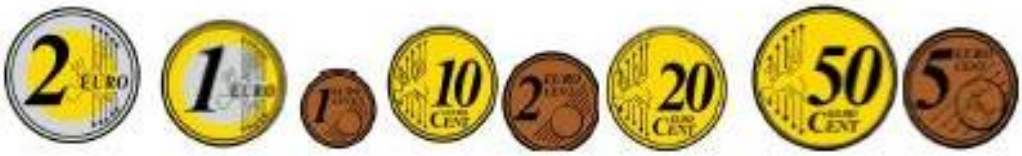

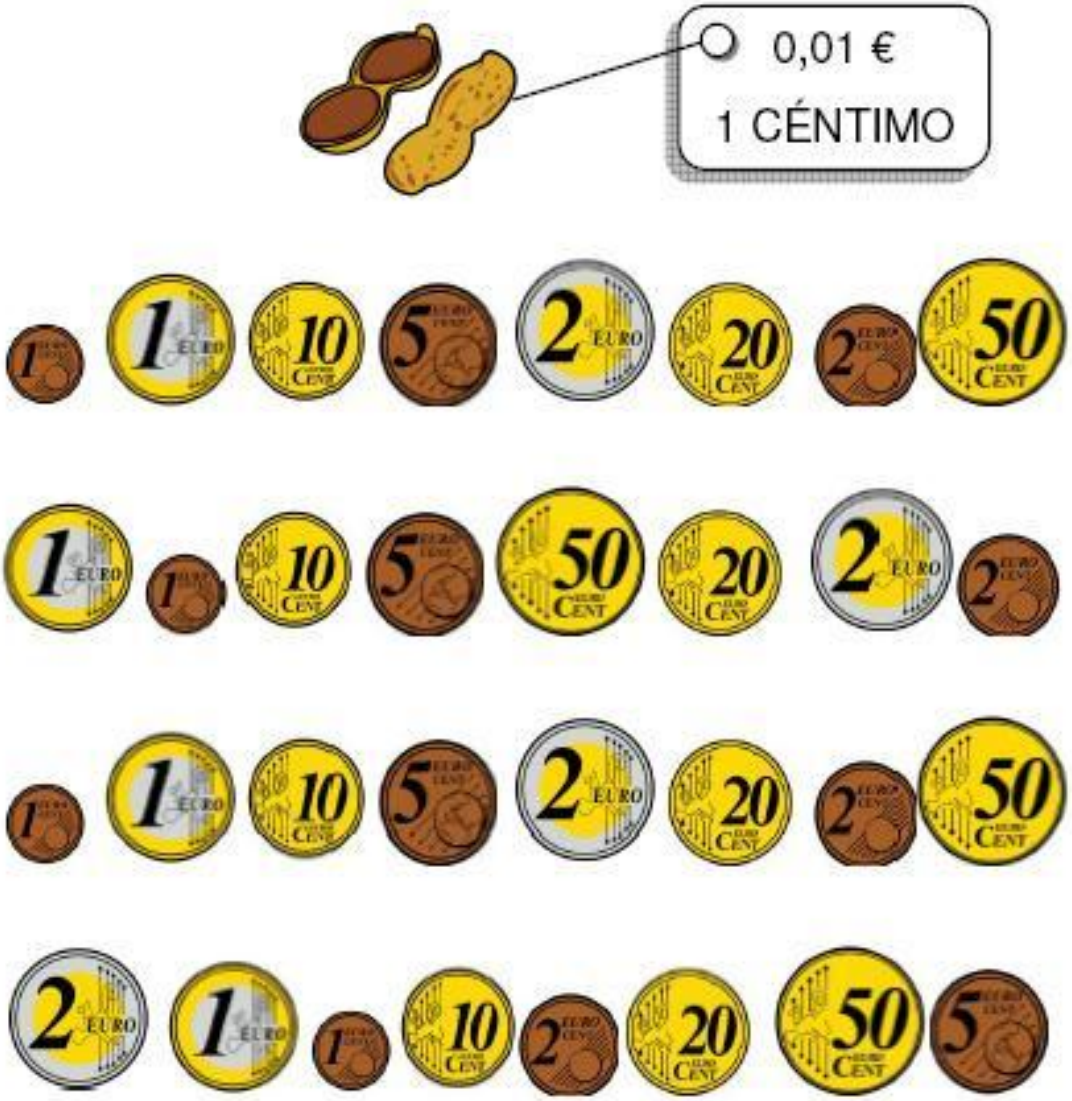
0,01 €
1 CÉNTIMO