Nome: **Data: / /**

Matemática para a vida **Prof.ª Eufrásia Bica**

VAMOS RESOLVER OS PROBLEMAS.

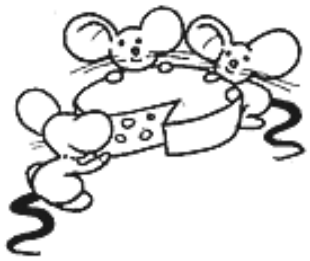	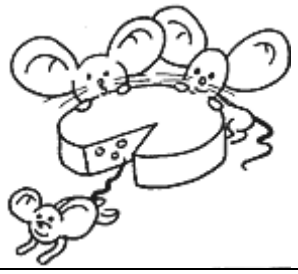	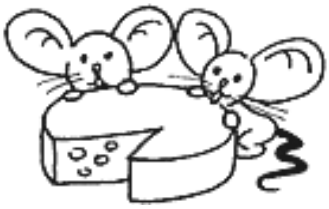
_____ RATINHOS ROEM O QUEIJO.	_____ FOI-SE EMBORA.	FICARAM _____.

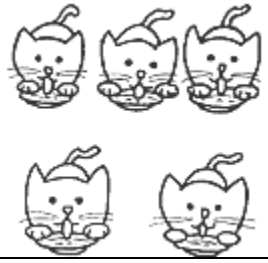	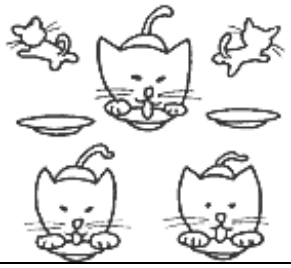	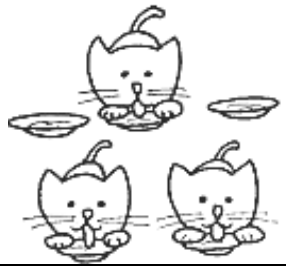
ESTÃO _____ GATOS A BEBER LEITE.	_____ JÁ TERMINARAM.	FICARAM _____.

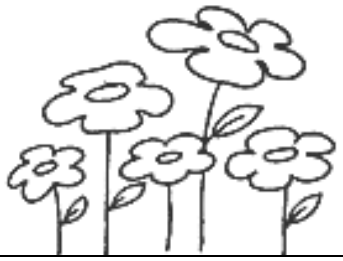	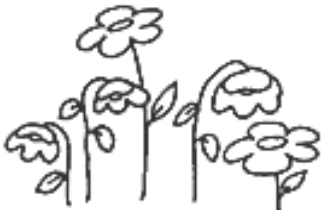	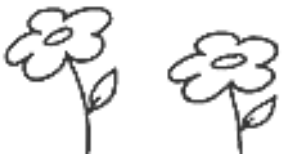
HAVIA _____ FLORES NO JARDIM.	MURCHARAM _____.	FICARAM _____.

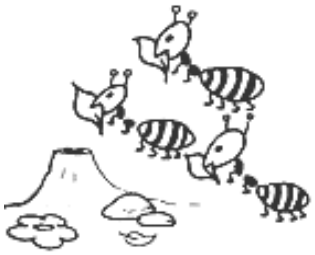	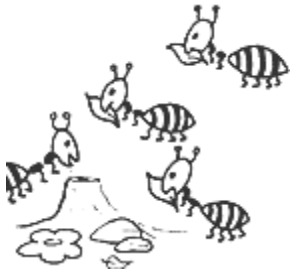	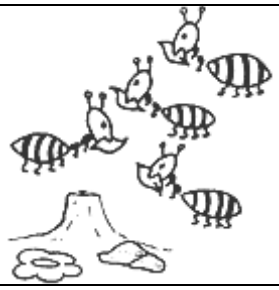
_____ FORMIGAS PROCURAM COMIDA.	MURCHARAM _____.	FICARAM _____.

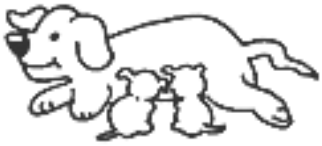	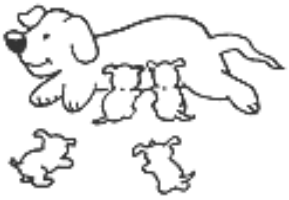	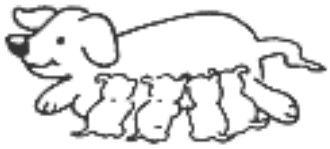
ESTÃO _____ CACHORRINHOS A MAMAR.	CHEGARAM _____.	AGORA SÃO _____.

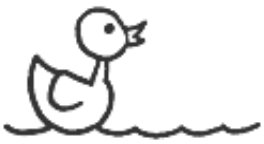	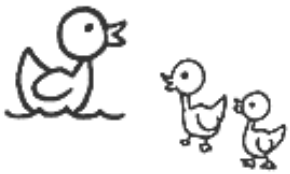	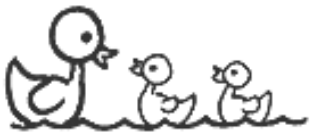
ESTÁ _____ PATO A NADAR.	CHEGARAM _____.	AGORA SÃO _____.

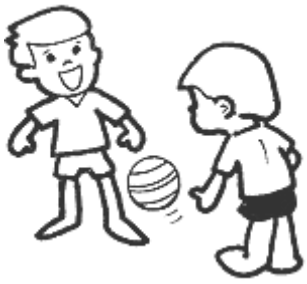	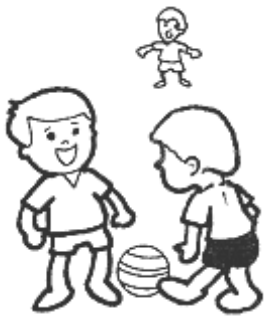	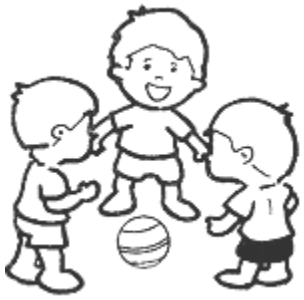
ESTÃO A BRINCAR _____ MENINOS.	CHEGOU _____ MENINO.	FICARAM _____ MENINOS.

PINTA OS ELEMENTOS DE CADA CONJUNTO.

USA UMA COR DIFERENTE PARA COMPLETARES OS CONJUNTOS DE ACORDO COM O NÚMERO.

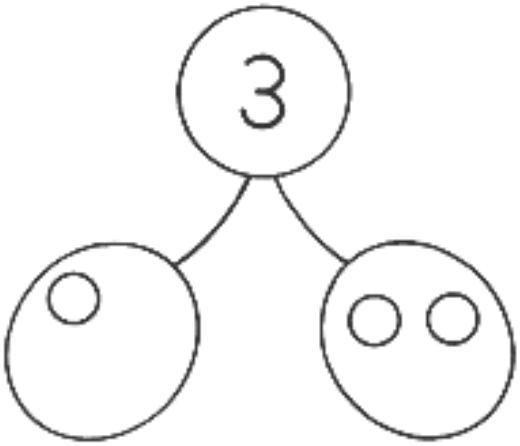

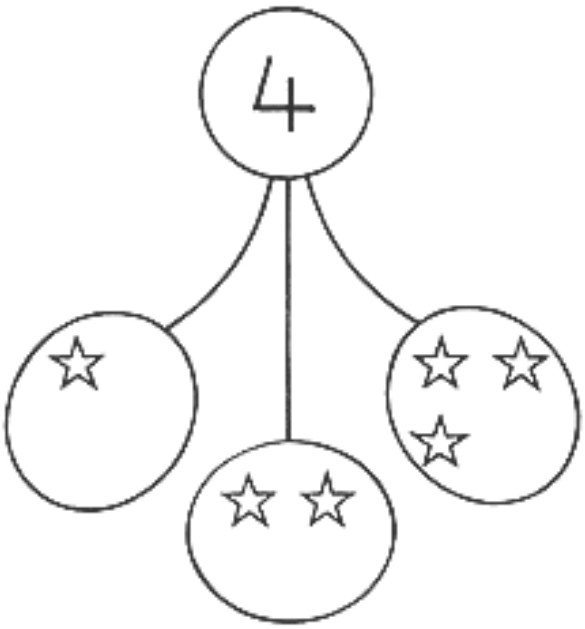

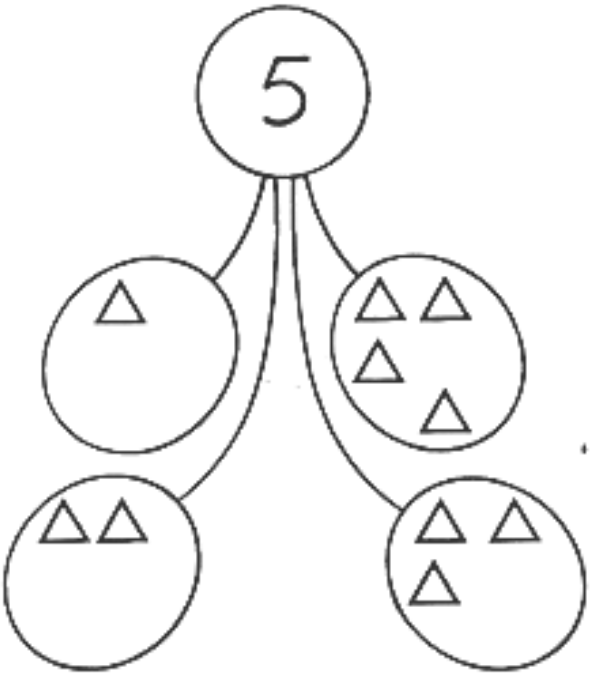

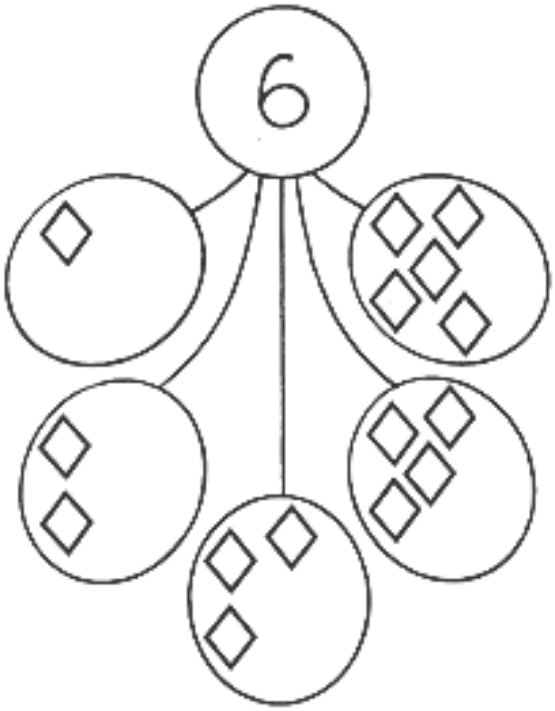

LIGA OS GRUPOS QUE TÊM A MESMA QUANTIDADE DE ELEMETOS.

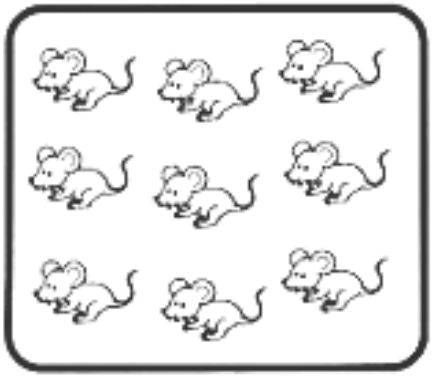

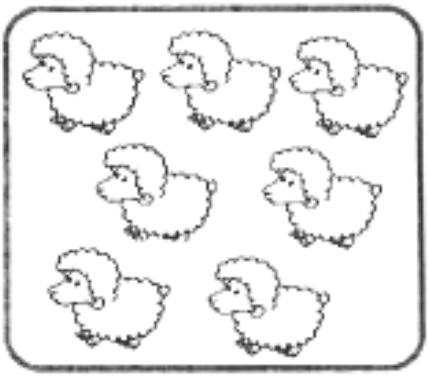

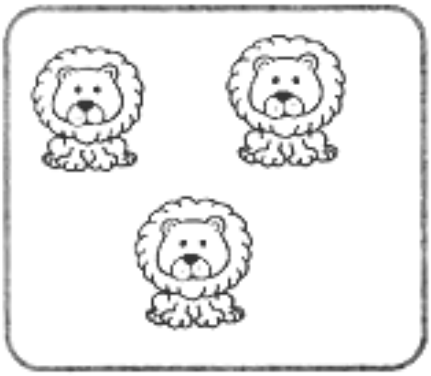

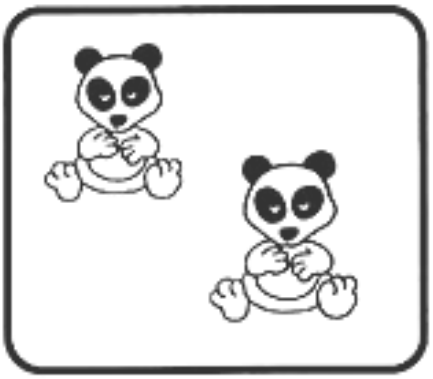

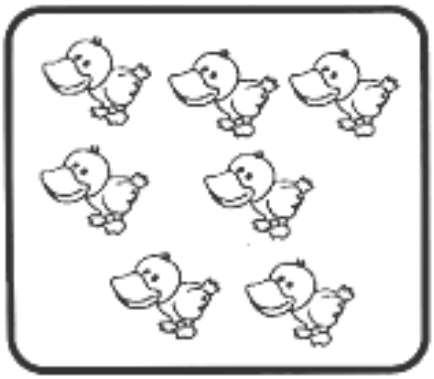

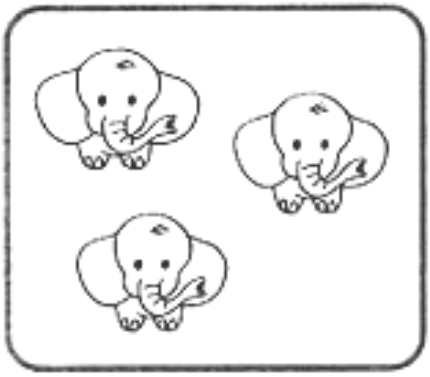

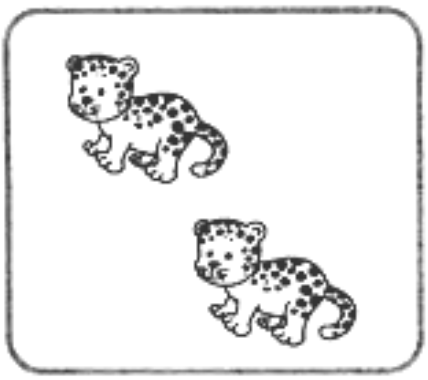

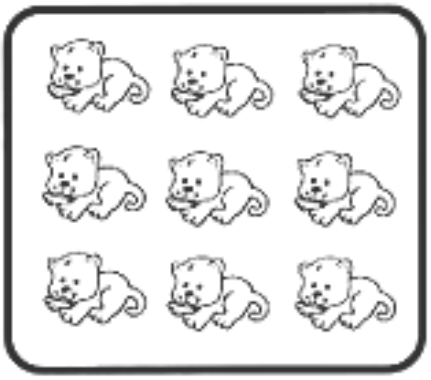

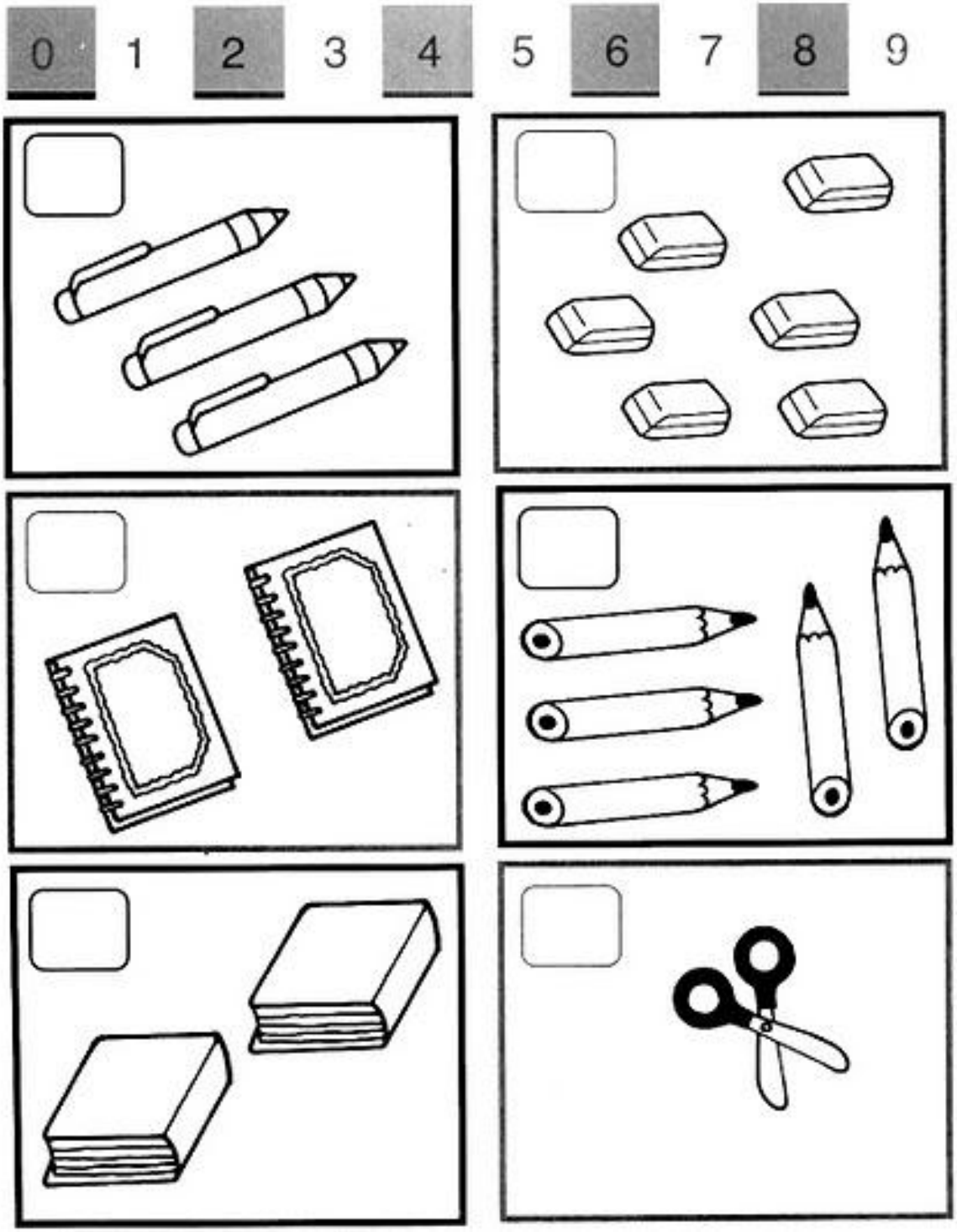

QUANTOS OBJETOS CORRESPONDEM AOS NÚMEROS DA BARRA? ESCREVE-OS NO QUADRADO CORRESPONDENTE.

ESCREVE OS NÚMEROS QUE NÃO USASTE.

_____

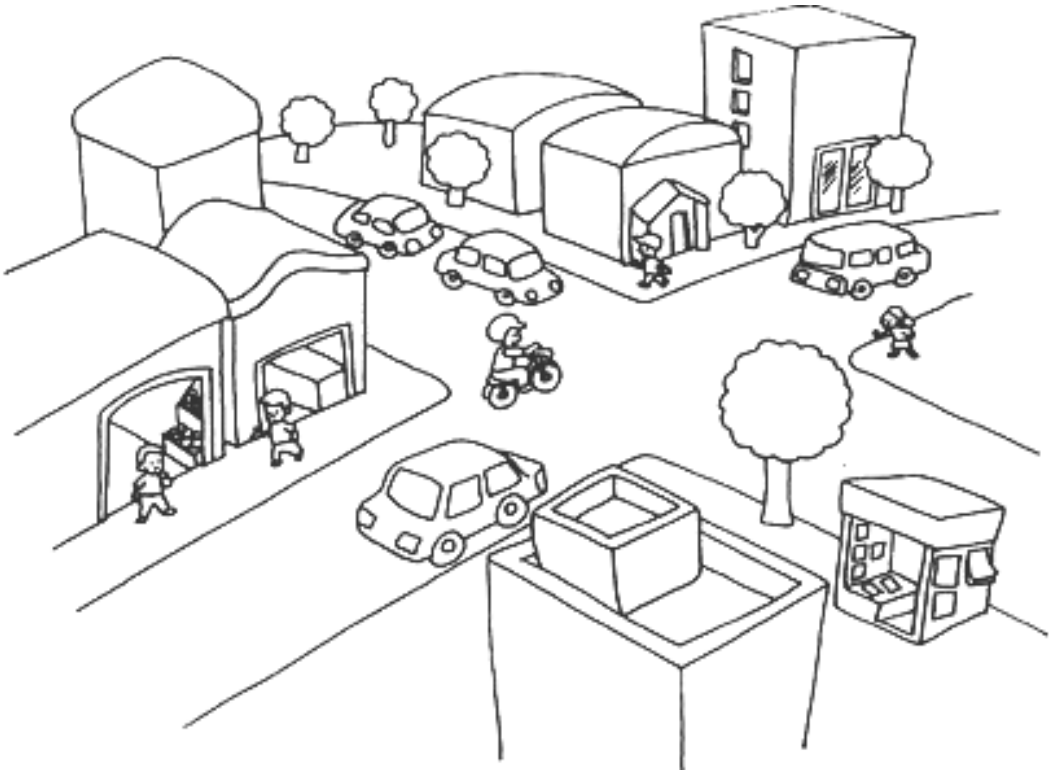

OBSERVA A IMAGEM.

QUANTOS SÃO? PINTA OS QUADRADINHOS OBSERVANDO A QUANTIDADE DE ELEMENTOS.

CARROS									
PESSOAS									
BANCAS DE JORNAL									
PRÉDIOS									
MOTOS									
ÁRVORES									

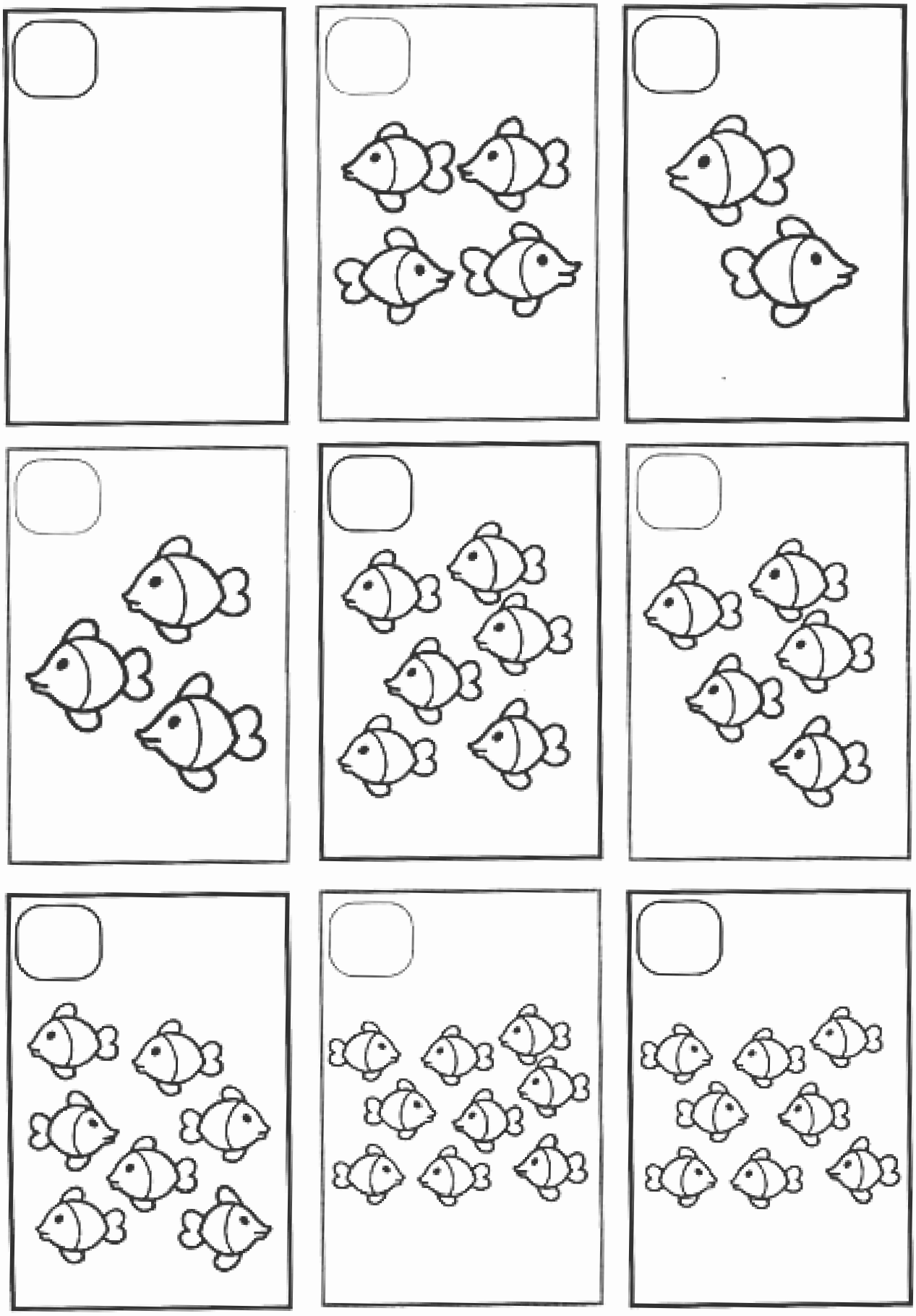

QUANTOS SÃO? ESCREVE O NÚMERO NO QUADRADINHO.